Name:_____

How many sides?

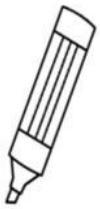

Count the sides on each shape and dab or color the matching numeral.

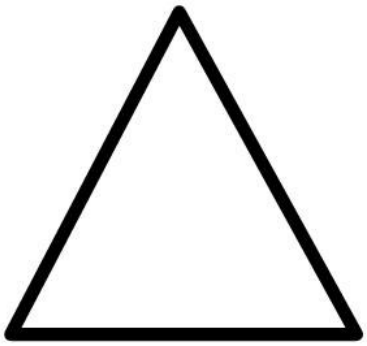

4 2 3

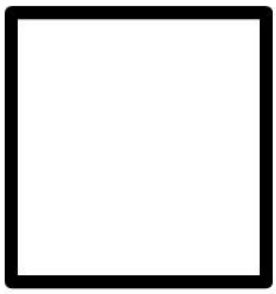

2 3 4

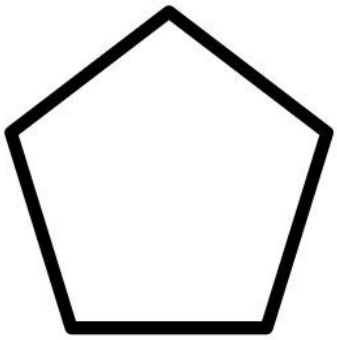

1 5 3

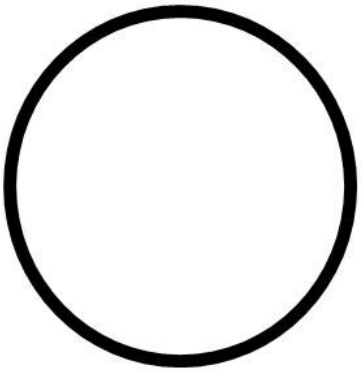

0 2 1

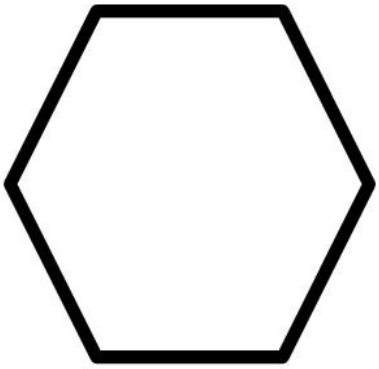

6 3 4

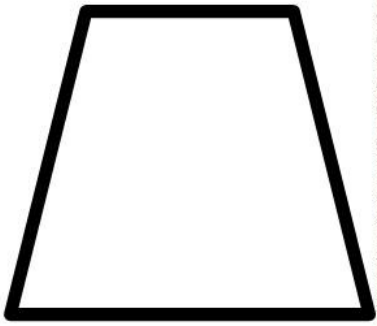

7 4 3

© 2016 Shiya Murphy, http://www.teacherspayteachers.com/Store/Eye-Popping-Fun-Resource

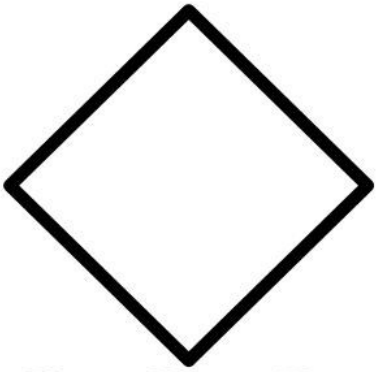

5 1 4

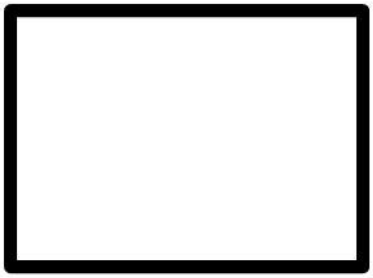

2 3 4

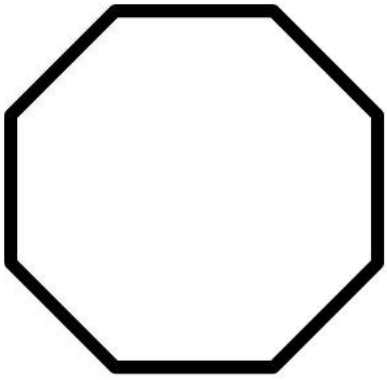

3 5 8

Name:_____

How many sides?

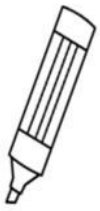

Count the sides on each shape and dab or color the matching numeral.

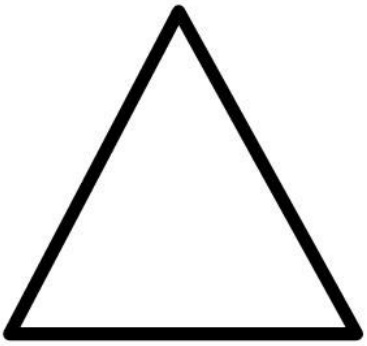

5 2 3

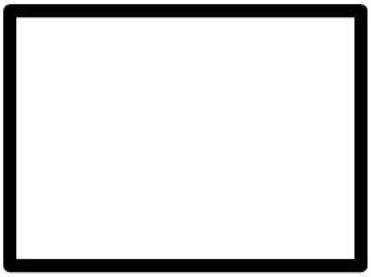

2 3 4

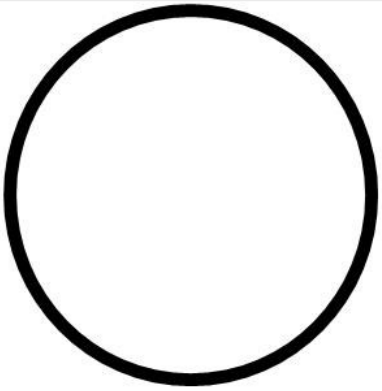

0 2 3

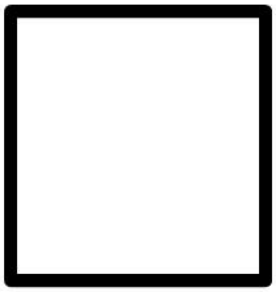

0 4 3

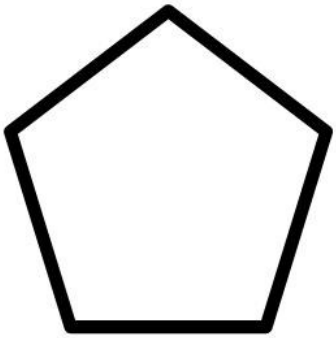

5 3 4

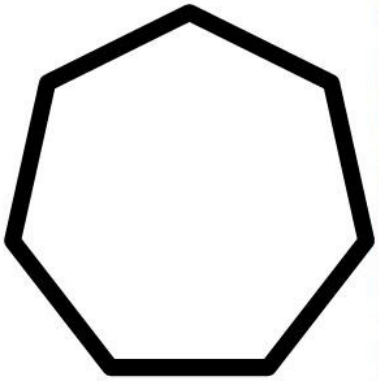

7 5 3

© 2016 Skye Humphy, http://www.teachergystteachers.com/Store/Eye-Popping-Fun-Resource

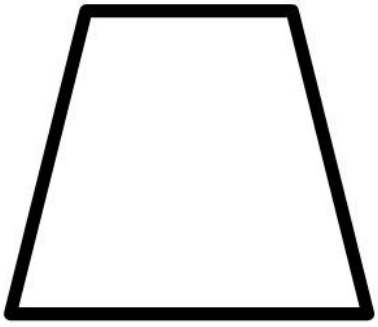

4 2 3

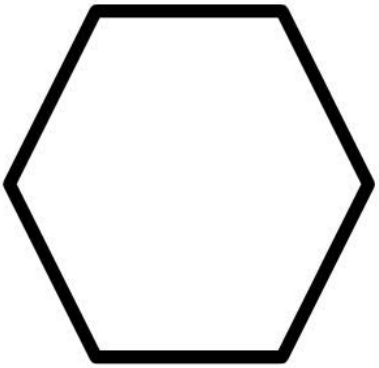

6 3 4

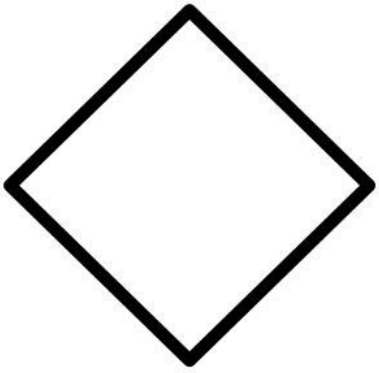

5 2 4